2nd grade

MY SUMMER MATH REVIEW

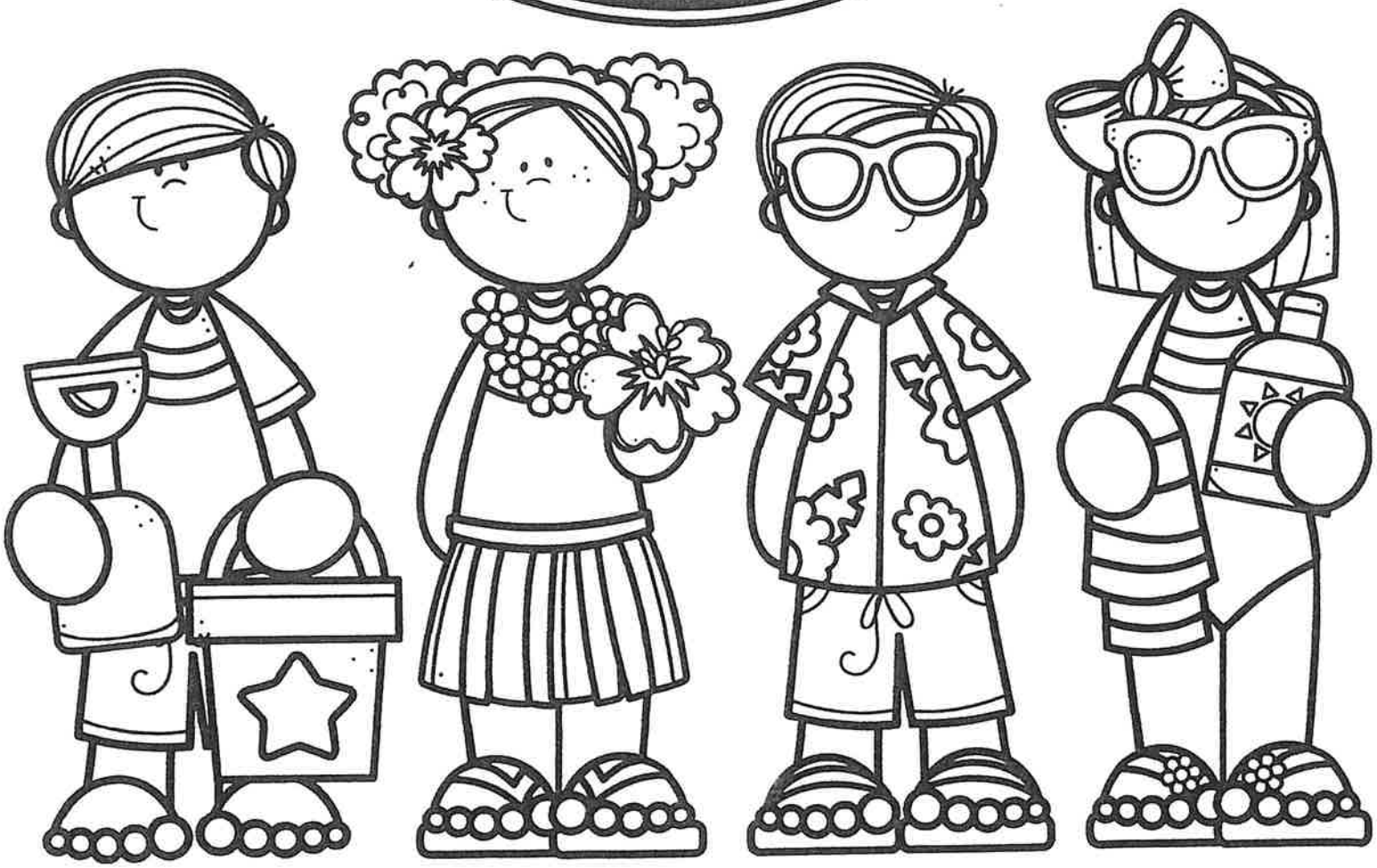

NAME: _____

© Busy Me Plus Three

Name: _____ Date: _____

PINEAPPLE NUMBER ORDER

Directions: Write the number that comes before and after.

	19			81	
	55			34	
	7			43	
	92			16	
	68			85	

© Busy Me Plus Three

Name: _____ Date: _____

SUMMER COUNT & GRAPH

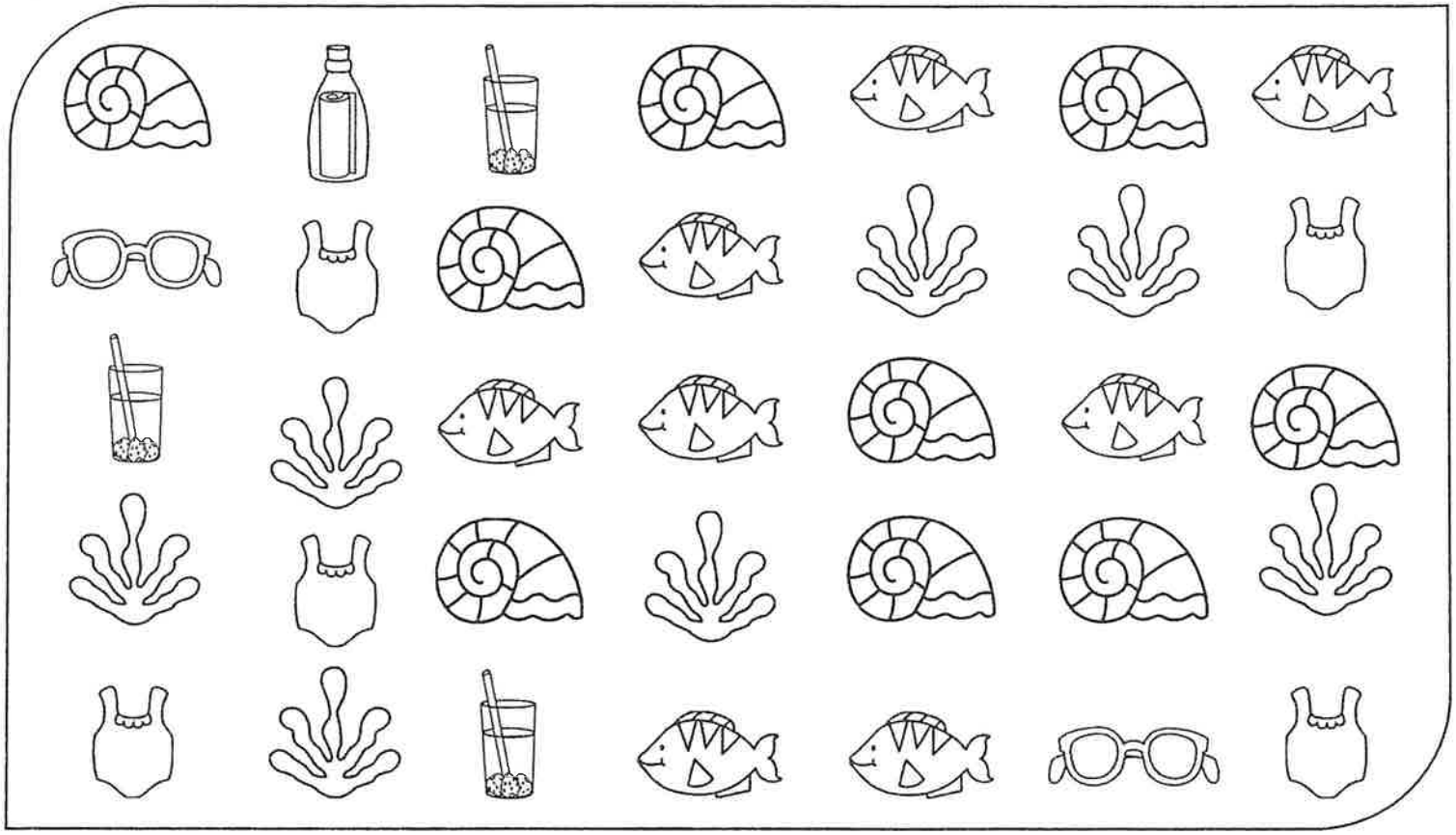

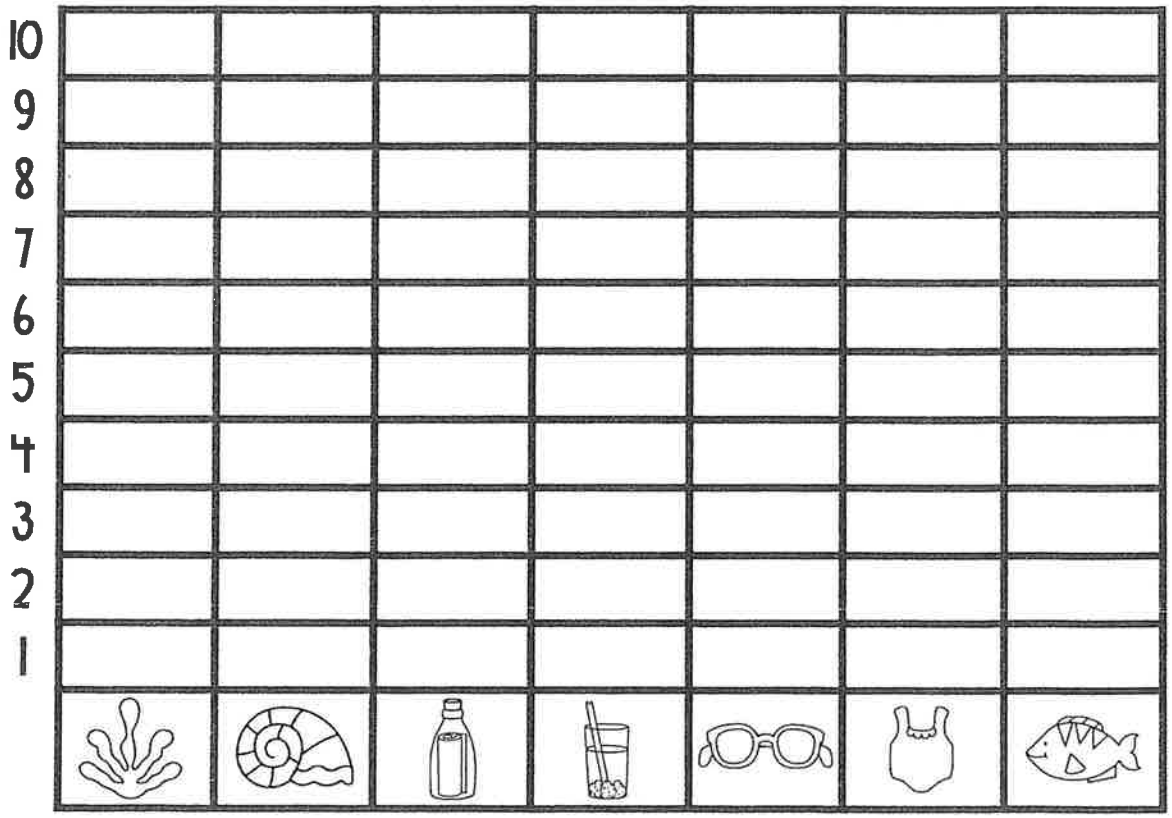

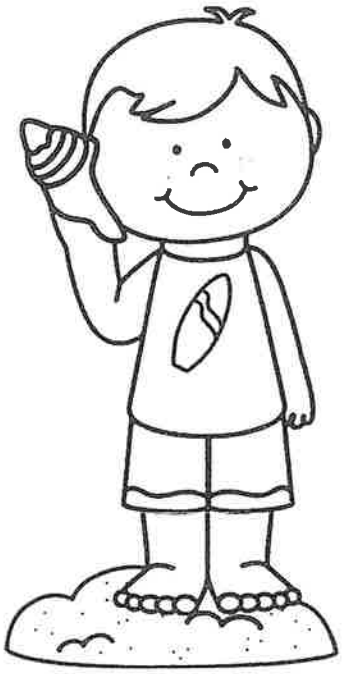

Directions: Count and graph the pictures.

© Busy Me Plus Three

Name: _____ Date: _____

BUCKETS of NUMBERS

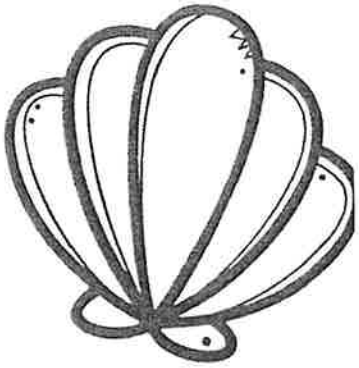

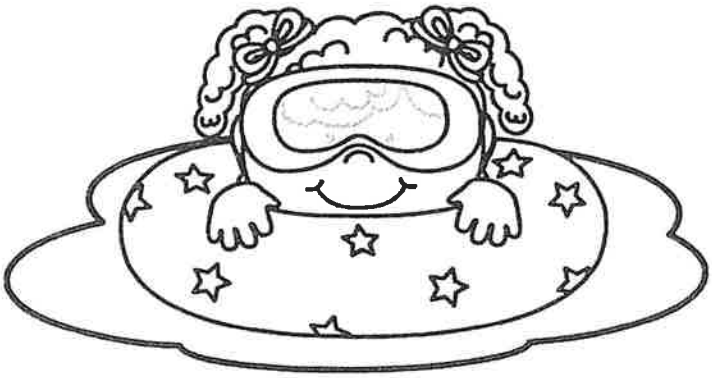

Directions: Fill the bucket with the missing number.

8 + ☐ = 12	☐ - 10 = 10
11 - 3 = ☐	2 + ☐ = 15
☐ - 6 = 9	16 - 7 = ☐
7 + ☐ = 14	☐ + 6 = 17
	20 - ☐ = 5

© Busy Me Plus Three

Name: _____ Date: _____

Solve AND Color

Directions: Solve the problem. Color the correct answer.

6 + 8 = _____	
10 - 1= _____	
15 - 7= _____	
8 + 8= _____	
11 - 4= _____	
7 + 7 = _____	
20 - 8= _____	

© Busy Me Plus Three

Name: _____ Date: _____

THE GREATEST and THE LEAST

Directions: Compare the four numbers. On the left, color the number that is the greatest. On the right, color the number that is the least.

Color the number that is THE GREATEST.	Color the number that is the LEAST.
14 26 37 9	20 42 75 55
82 61 49 81	13 32 91 12
70 95 10 66	32 40 21 29
54 56 52 58	92 30 31 88
77 41 37 17	19 22 45 63
34 24 64 44	88 28 16 48
6 99 18 76	7 26 15 8

© Busy Me Plus Three

Name: _____ Date: _____

BASE TEN BUCKETS

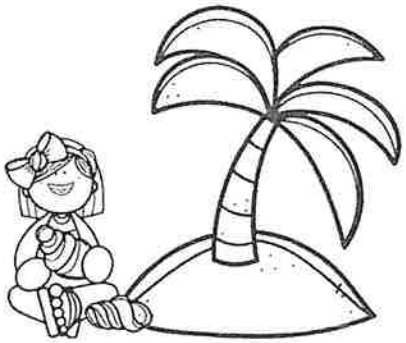

Directions: Count the base ten blocks. Then, color the correct number of buckets.

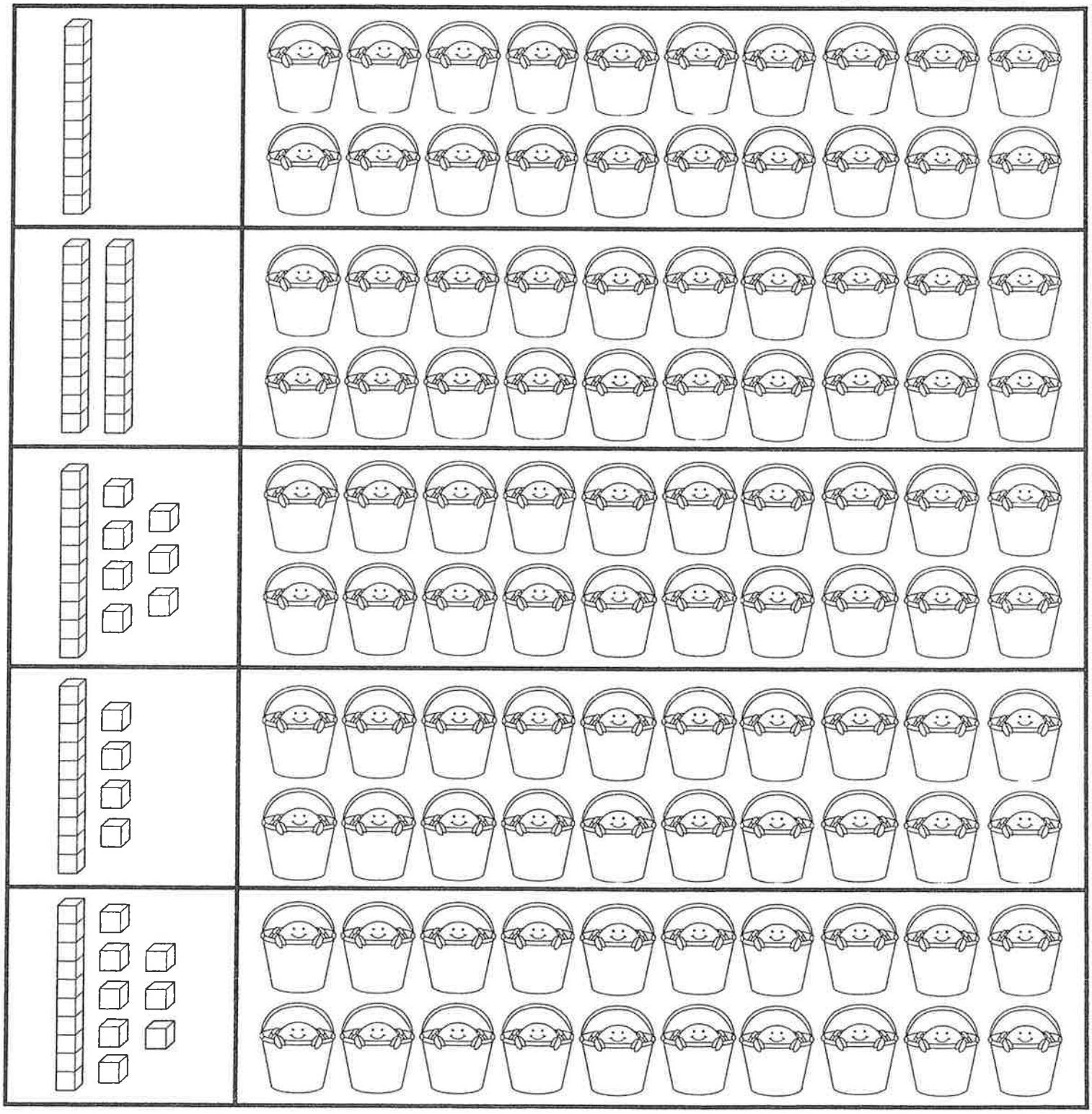

© Busy Me Plus Three

Name: _____ Date: _____

COLOR ODD OR EVEN

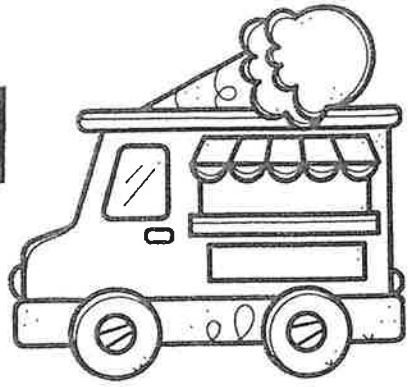

Directions: Color the number red if it is even and blue if it is odd.

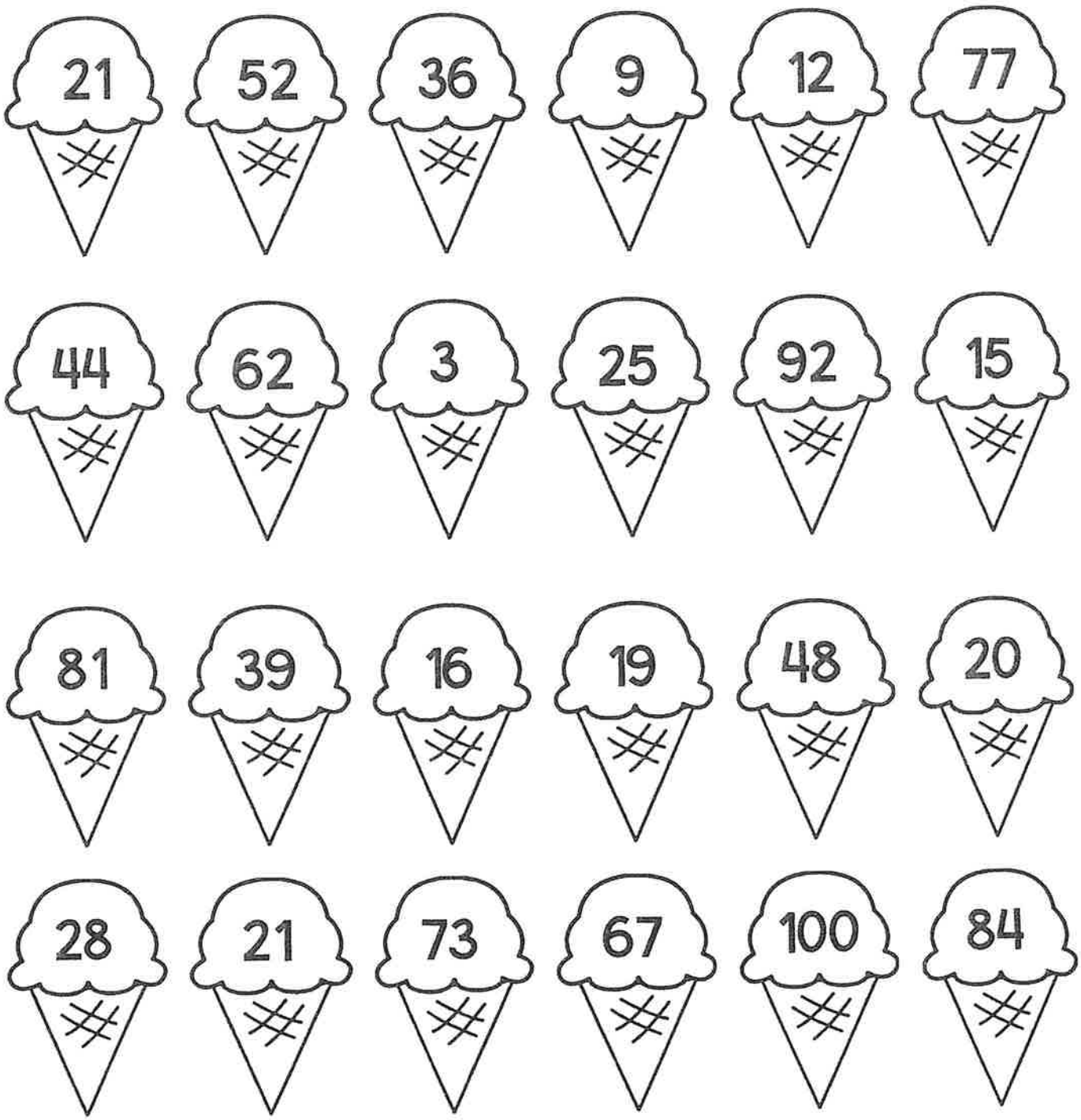

© Busy Me Plus Three

Name: _____ Date: _____

IT'S BEACH TIME

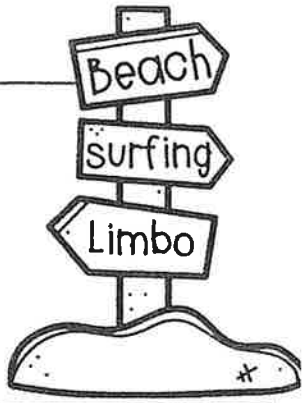

Directions: Color the clocks with the correct time.

5:30				
10:00				
3:30				
2:00				
12:30				
6:00				
9:30				

© Busy Me Plus Three

Name: _____ Date: _____

COOL COINS

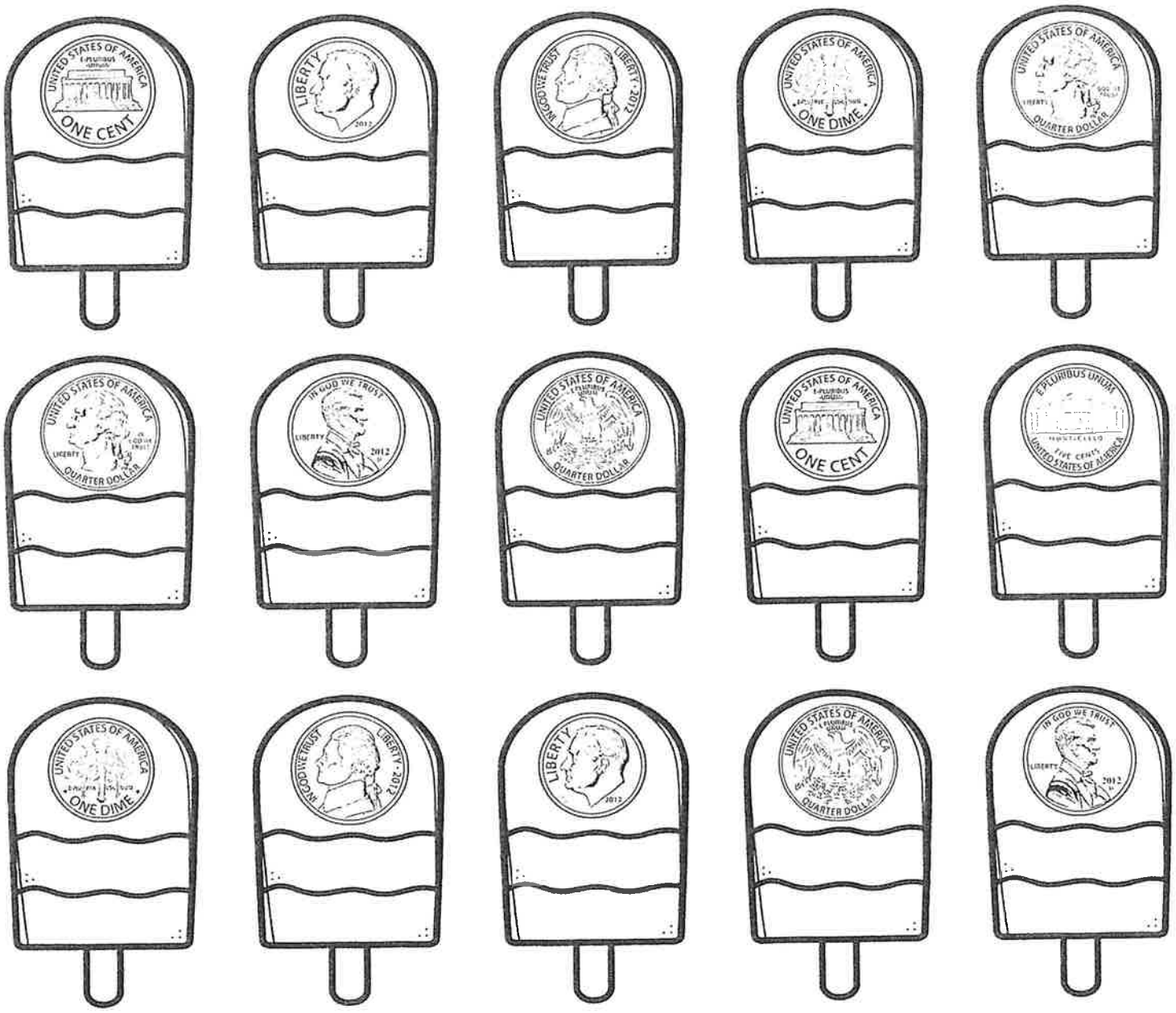

Directions: Color the coins according to the key at the top.

YELLOW PENNY	BLUE DIME
PINK NICKEL	GREEN QUARTER

© Busy Me Plus Three

Name: _____ Date: _____

SUMMER **PLACE** Value

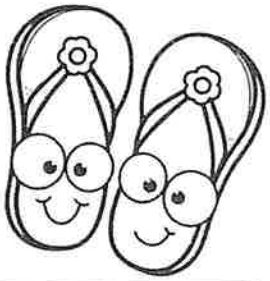

Directions: Write the expanded form of the numbers below.

35	30 + 5	80	+
29	+	12	+
67	+	95	+
53	+	24	+
41	+	58	+
18	+	73	+
76	+	39	+

© Busy Me Plus Three

Name: _____ Date: _____

SUMMER SHAPES

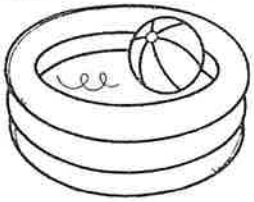

Directions: Cut out the pictures at the bottom. Paste them where it match that shape.

CONE	SPHERE	RECTANGULAR PRISM

CYLINDER	TRIANGULAR PRISM	CUBE

© Busy Me Plus Three

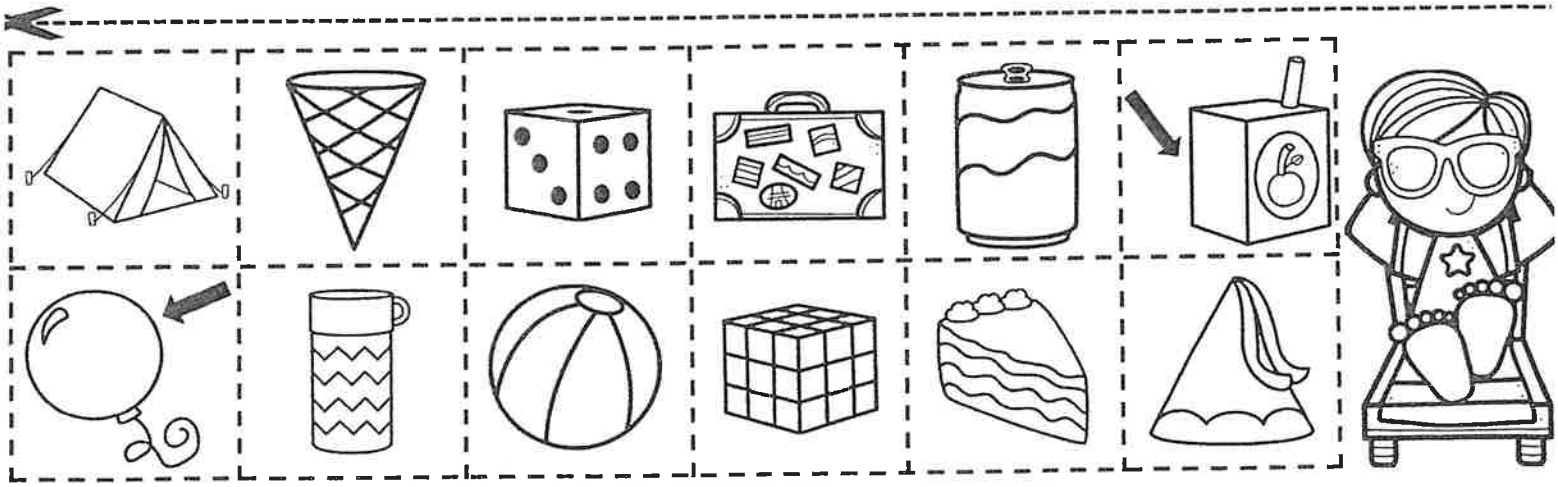